Mathematics

To subtract by counting back using a number line

Miss Charlton

Independent task 1

1)

First	Then	Now
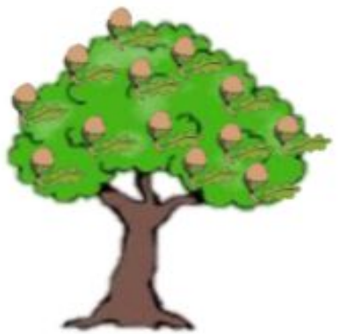	– 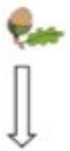	?

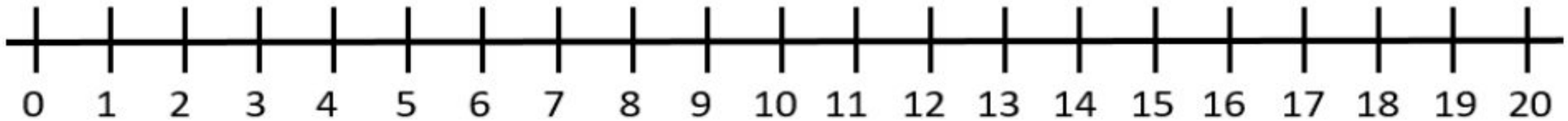

whole	subtract	part	is equal to	part
	–		=	

Independent task 2

2)

First	Then	Now
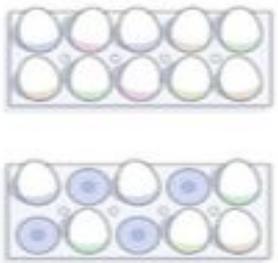	– 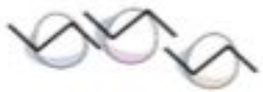	?

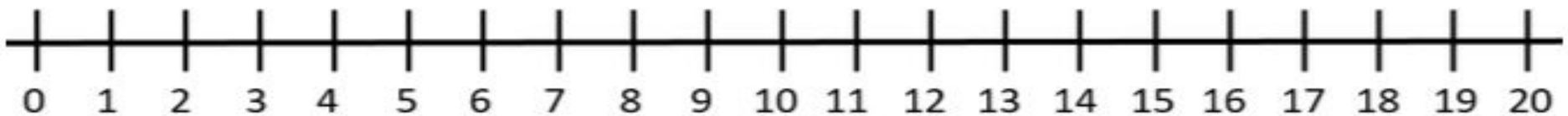

whole	subtract	part	is equal to	part
	–		=	

Independent task 3

3)

First	Then	Now
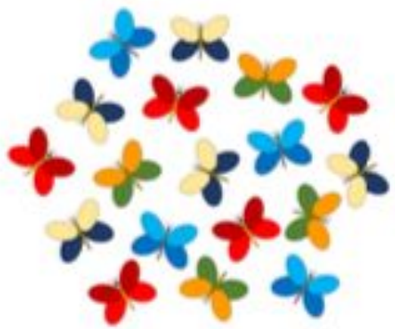	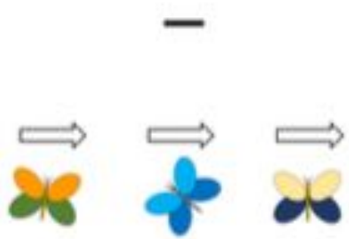	?

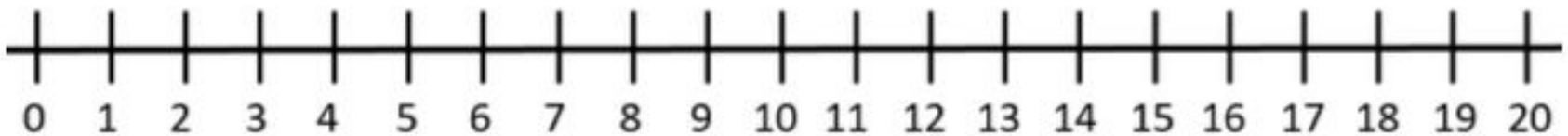

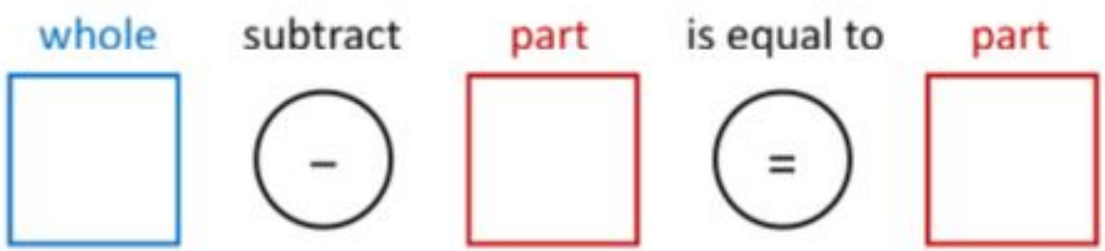

Independent task 4

4)

First	Then	Now
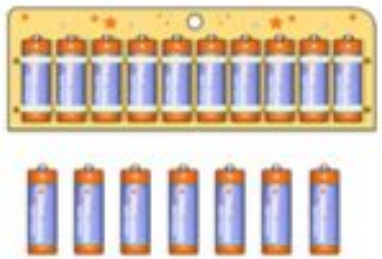	– 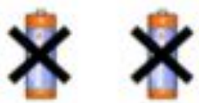	?

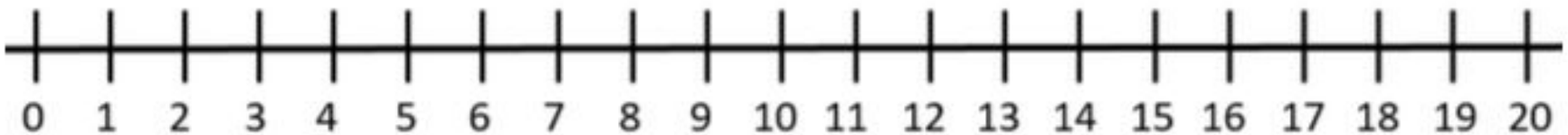

whole	subtract	part	is equal to	part
	–		=	

Answers 1

1)

First	Then	Now
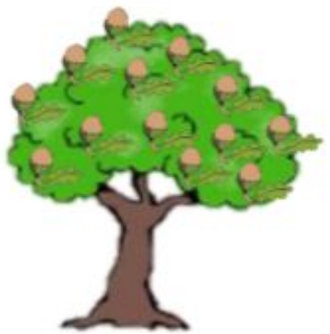	– 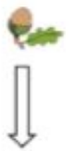	?

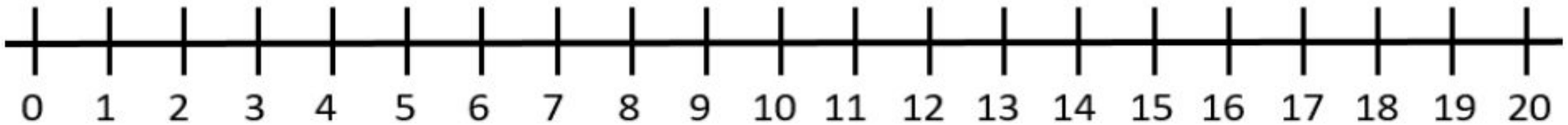

whole	subtract	part	is equal to	part
13	–	1	=	14

Answers 2

2)

First	Then	Now
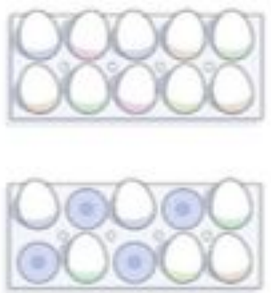	– 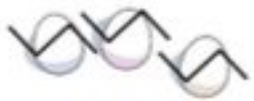	?

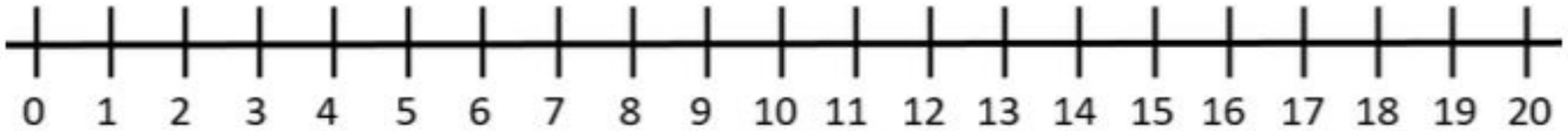

whole	subtract	part	is equal to	part
16	–	3	=	13

Answers 3

3)

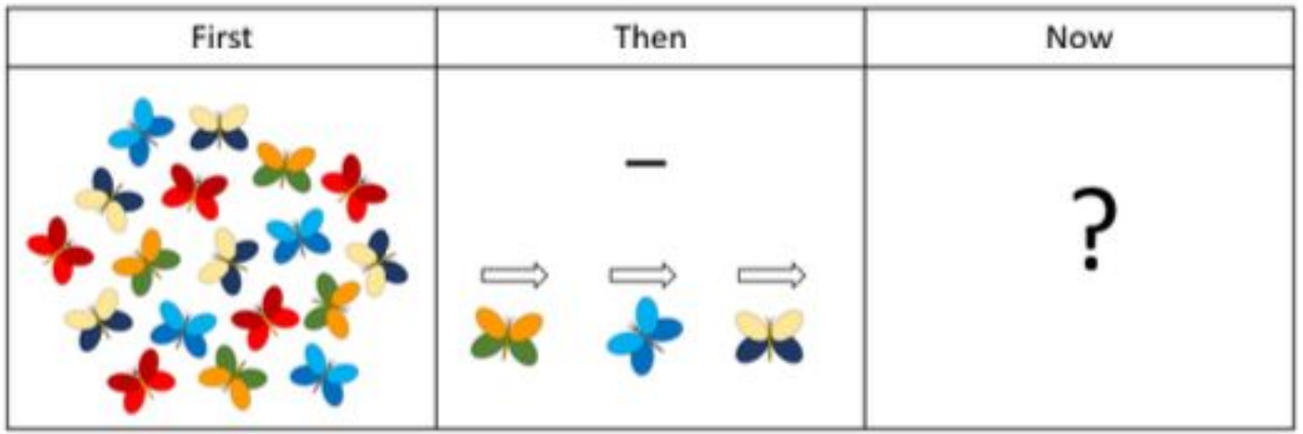

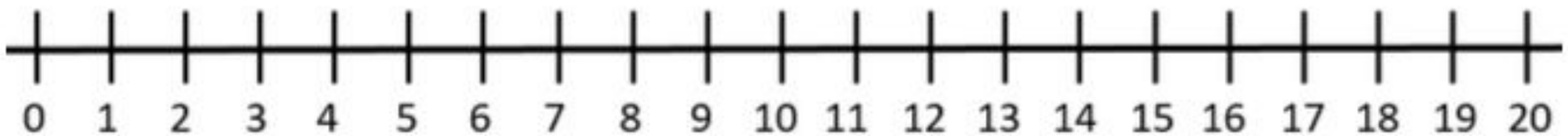

whole	subtract	part	is equal to	part
18	–	3	=	15

Answers 4

4)

First	Then	Now
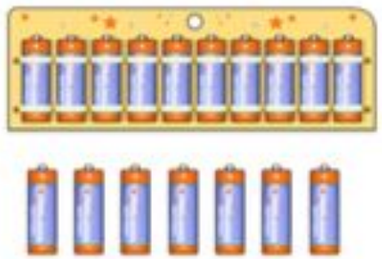	–	?

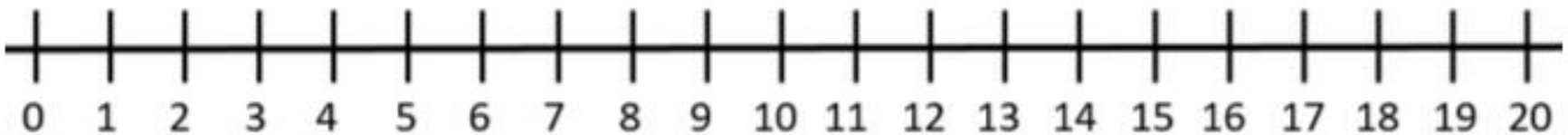

whole	subtract	part	is equal to	part
17	–	2	=	15